HICON SERIES

CLASS 2 LESSON 4

MATHEMATICS
MULTIPLICATION

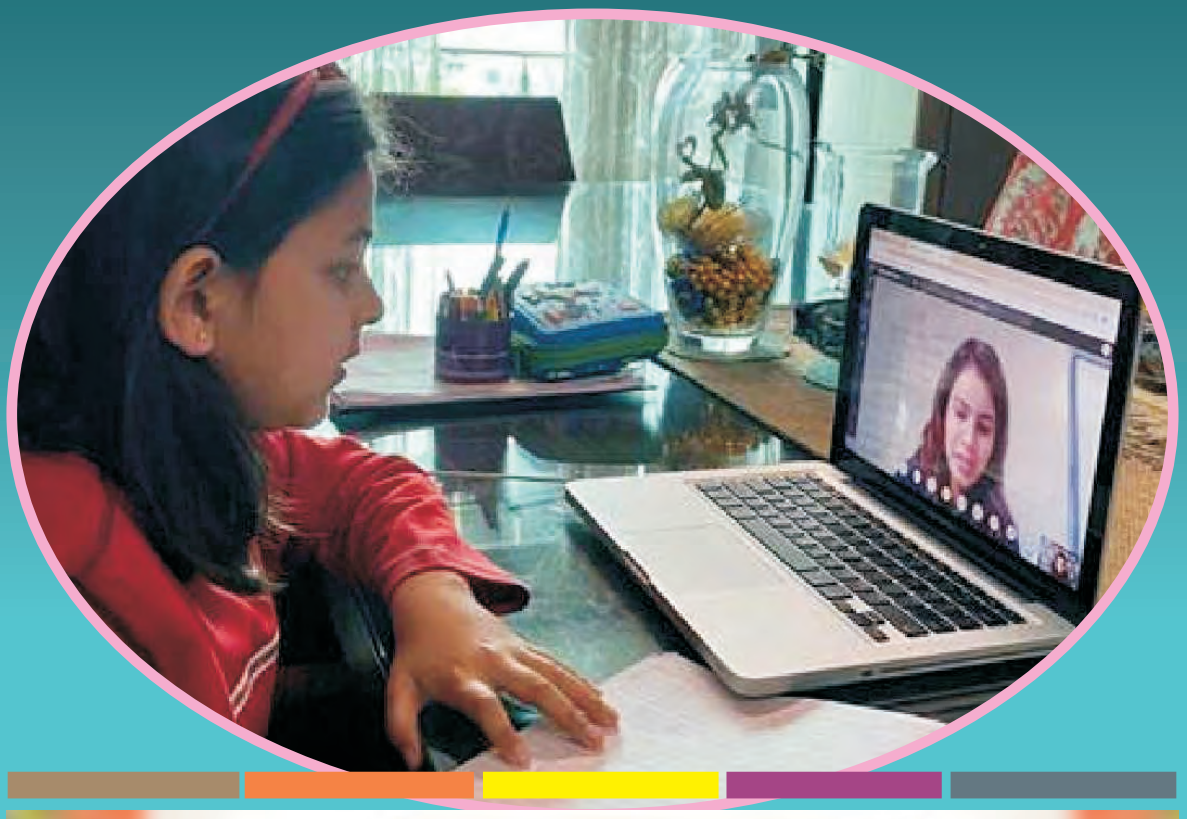

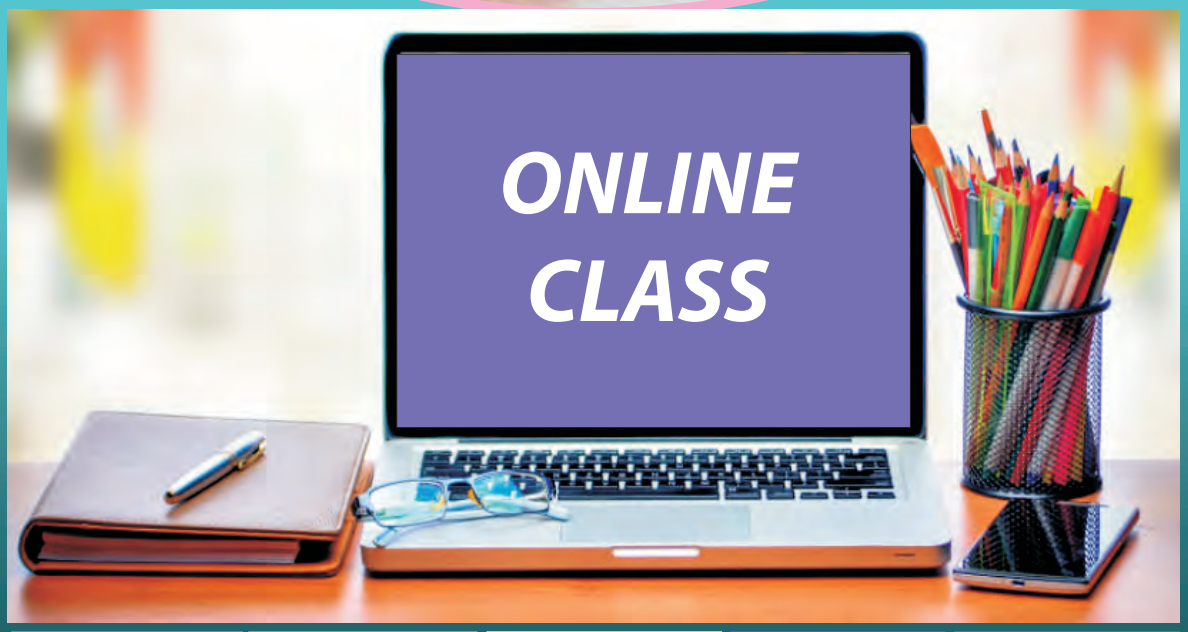

CLICK HERE TO ACTIVATE

LESSON

PART 5

4

MULTIPLICATION

READY ... STEADY

Write the following as multiplication statements.

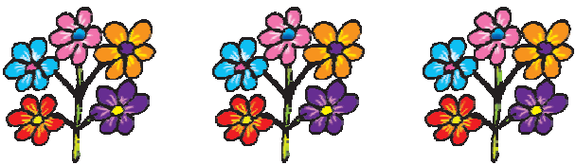

5 + 5 + 5 = ☐ = ◯

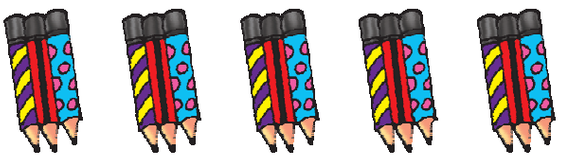

3 + 3 + 3 + 3 + 3 = ☐ = ◯

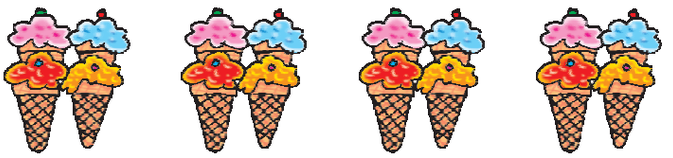

4 + 4 + 4 + 4 = ☐ = ◯

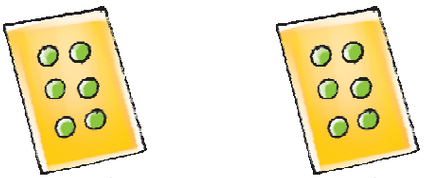

6 + 6 = ☐ = ◯

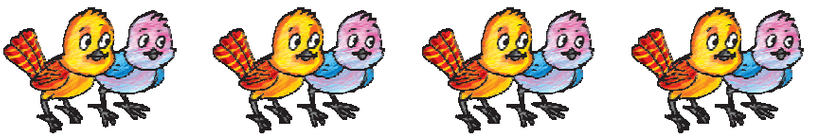

2 + 2 + 2 + 2 = ☐ = ◯

REPEATED ADDITION IS MULTIPLICATION

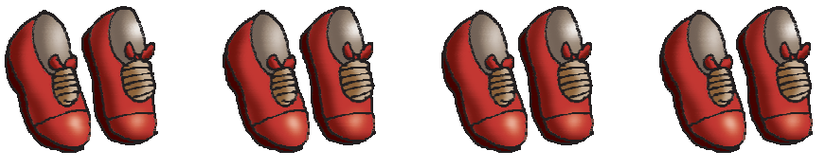

2 + 2 + 2 + 2 = 8

There are 4 groups of 2 shoes each.

How many shoes in all ?

How many times did we add 2 to get 8 ? ____ times.

We say that : 4 times 2 equals 8

or 4 times 2 are 8

We write this as : $4 \times 2 = 8$

Number of groups — Number in each group — Total number

'×' means 'to multiply'. When each group has the same number of objects, we multiply to find the answer.

Repeated addition is multiplication.

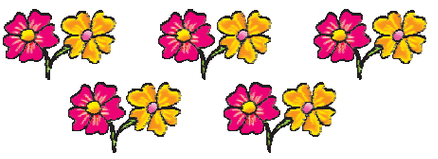

Count and write.

Number of groups : _____

Number of flowers in each group : _____

Total number of flowers = _____ × _____ = _____

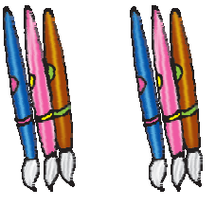

Number of groups : _____

Number of brushes in each group : _____

Total number of brushes = _____ × _____ = _____

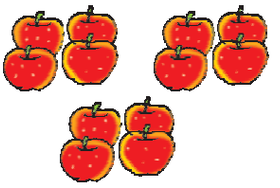

Number of groups : _____

Number of apples in each group : _____

Total number of apples = _____ × _____ = _____

MULTIPLICATION ON THE NUMBER LINE

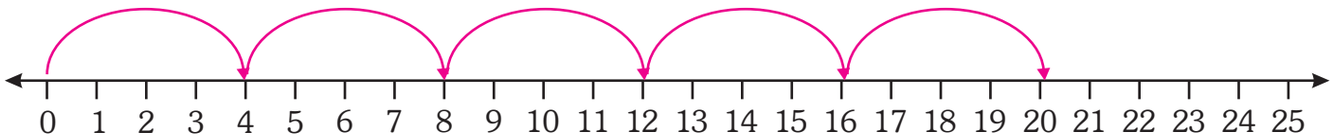

Example : Multiply 4 by 5.

$4 \times 5 = \boxed{20}$

Multiply the following using the number line.

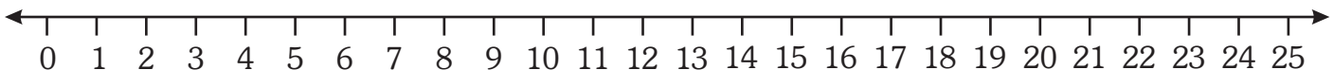

$6 \times 4 = \boxed{}$

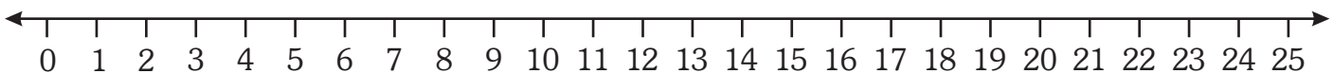

$3 \times 7 = \boxed{}$

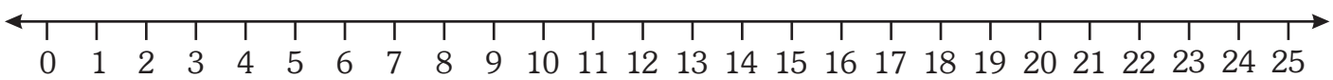

$5 \times 3 = \boxed{}$

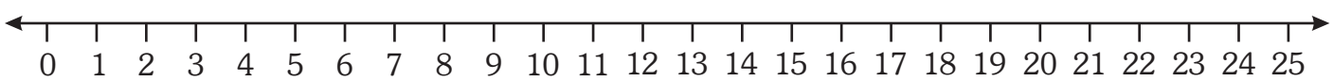

$8 \times 2 = \boxed{}$

MULTIPLICATION TABLES

Table of 5

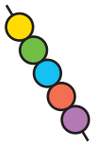	1 time 5 is 5	1 × 5 = ____
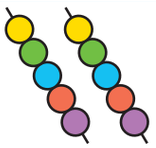	2 times 5 is 10	2 × 5 = ____
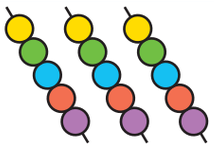	3 times 5 is 15	3 × 5 = ____
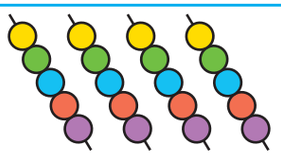	4 times 5 is 20	4 × 5 = ____
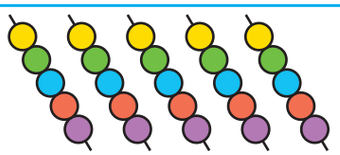	5 times 5 is 25	5 × 5 = ____
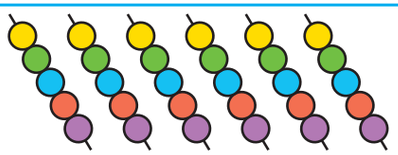	6 times 5 is 30	6 × 5 = ____
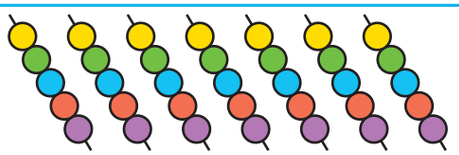	7 times 5 is 35	7 × 5 = ____
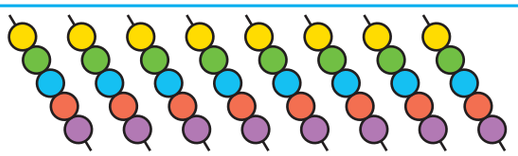	8 times 5 is 40	8 × 5 = ____
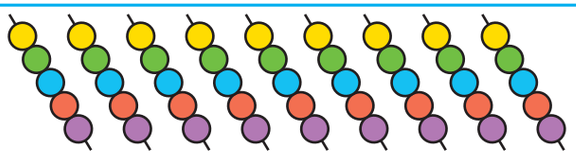	9 times 5 is 45	9 × 5 = ____
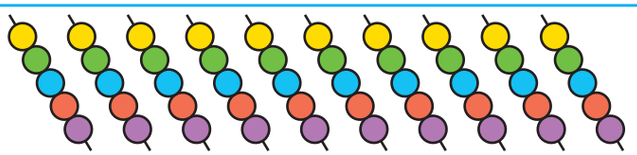	10 times 5 is 50	10 × 5 = ____

Table of 6

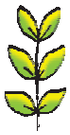	1 time 6 is 6	$1 \times 6 =$ ____
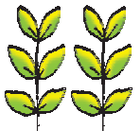	2 times 6 is 12	$2 \times 6 =$ ____
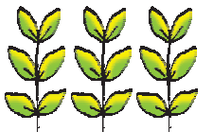	3 times 6 is 18	$3 \times 6 =$ ____
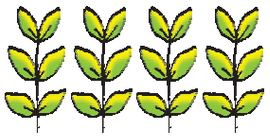	4 times 6 is 24	$4 \times 6 =$ ____
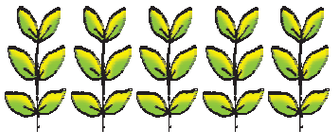	5 times 6 is 30	$5 \times 6 =$ ____
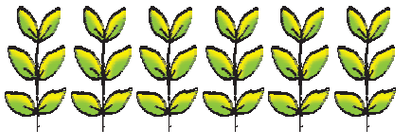	6 times 6 is 36	$6 \times 6 =$ ____
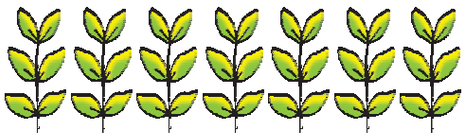	7 times 6 is 42	$7 \times 6 =$ ____
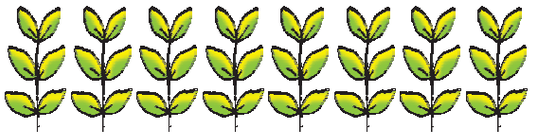	8 times 6 is 48	$8 \times 6 =$ ____
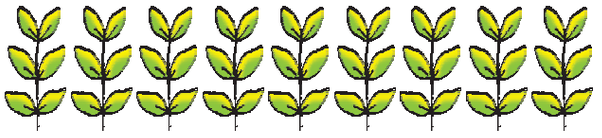	9 times 6 is 54	$9 \times 6 =$ ____
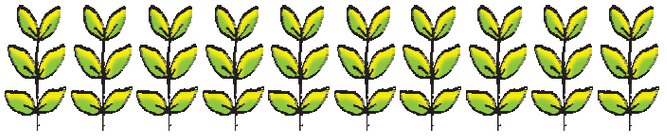	10 times 6 is 60	$10 \times 6 =$ ____

Table of 7

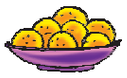	1 time 7 is 7	1 × 7 = ____
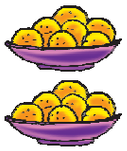	2 times 7 is 14	2 × 7 = ____
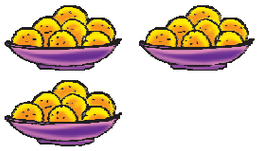	3 times 7 is 21	3 × 7 = ____
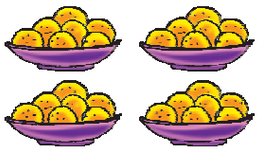	4 times 7 is 28	4 × 7 = ____
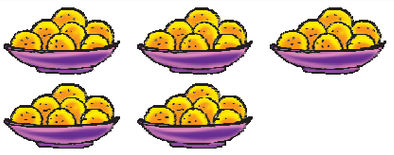	5 times 7 is 35	5 × 7 = ____
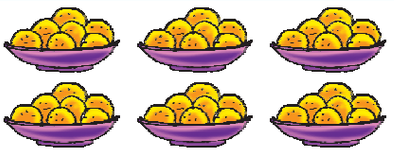	6 times 7 is 42	6 × 7 = ____
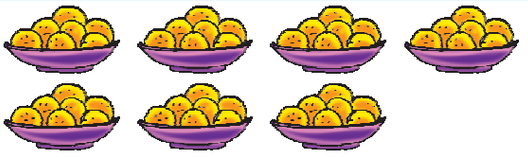	7 times 7 is 49	7 × 7 = ____
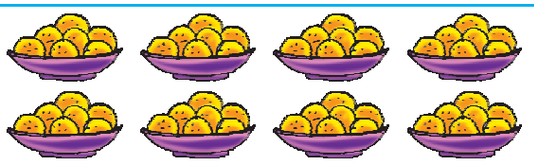	8 times 7 is 56	8 × 7 = ____
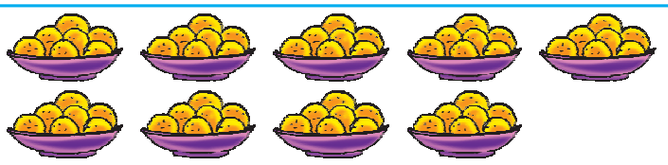	9 times 7 is 63	9 × 7 = ____
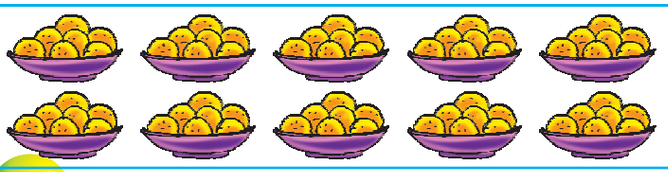	10 times 7 is 70	10 × 7 = ____

Table of 8

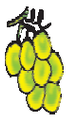	1 time 8 is 8	1 × 8 = ____
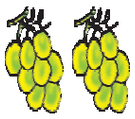	2 times 8 is 16	2 × 8 = ____
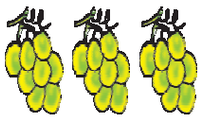	3 times 8 is 24	3 × 8 = ____
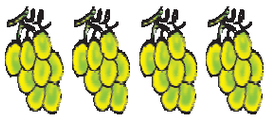	4 times 8 is 32	4 × 8 = ____
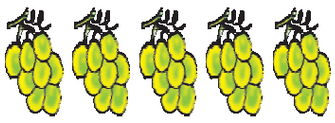	5 times 8 is 40	5 × 8 = ____
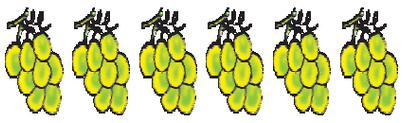	6 times 8 is 48	6 × 8 = ____
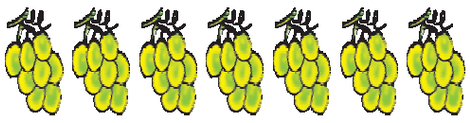	7 times 8 is 56	7 × 8 = ____
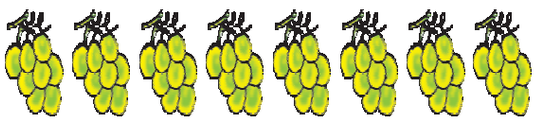	8 times 8 is 64	8 × 8 = ____
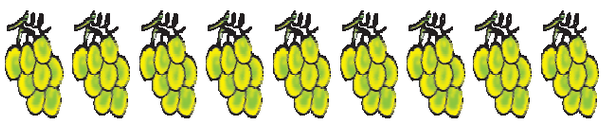	9 times 8 is 72	9 × 8 = ____
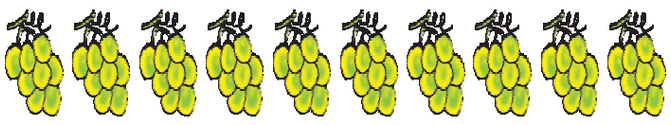	10 times 8 is 80	10 × 8 = ____

Table of 9

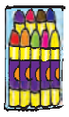	1 time 9 is 9	1 × 9 = ____
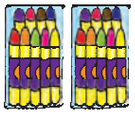	2 times 9 is 18	2 × 9 = ____
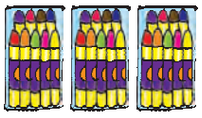	3 times 9 is 27	3 × 9 = ____
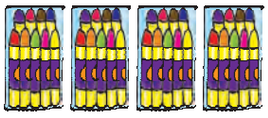	4 times 9 is 36	4 × 9 = ____
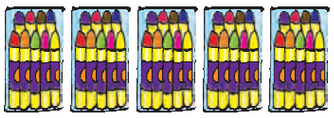	5 times 9 is 45	5 × 9 = ____
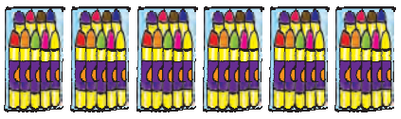	6 times 9 is 54	6 × 9 = ____
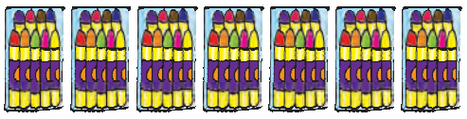	7 times 9 is 63	7 × 9 = ____
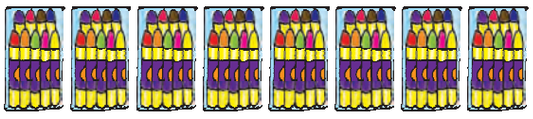	8 times 9 is 72	8 × 9 = ____
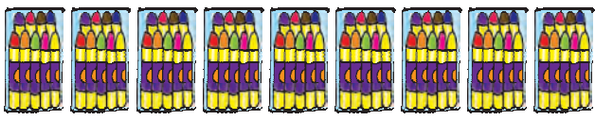	9 times 9 is 81	9 × 9 = ____
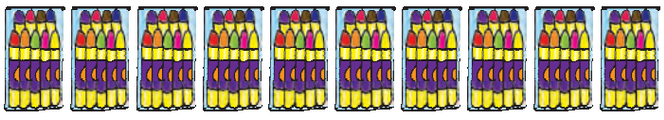	10 times 9 is 90	10 × 9 = ____

Table of 10

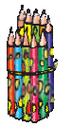	1 time 10 is 10	1 × 10 = ____
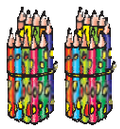	2 times 10 is 20	2 × 10 = ____
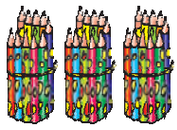	3 times 10 is 30	3 × 10 = ____
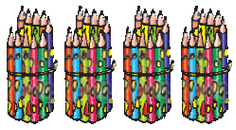	4 times 10 is 40	4 × 10 = ____
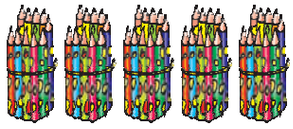	5 times 10 is 50	5 × 10 = ____
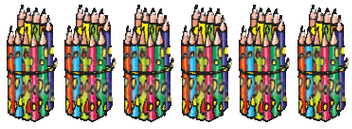	6 times 10 is 60	6 × 10 = ____
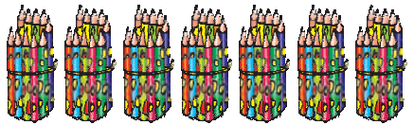	7 times 10 is 70	7 × 10 = ____
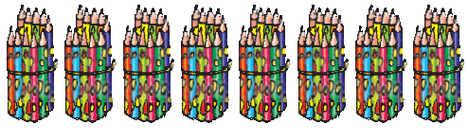	8 times 10 is 80	8 × 10 = ____
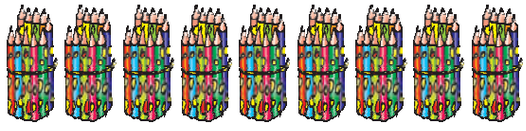	9 times 10 is 90	9 × 10 = ____
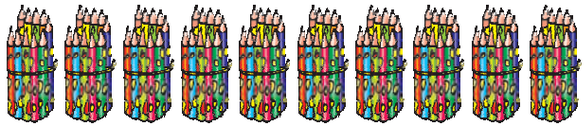	10 times 10 is 100	10 × 10 = ____

Fill in the blanks

$1 \times 8 =$	$5 \times 5 =$	$4 \times 7 =$
$6 \times 7 =$	$2 \times 6 =$	$5 \times 6 =$
$8 \times 9 =$	$7 \times 4 =$	$1 \times 9 =$
$9 \times 3 =$	$3 \times 5 =$	$3 \times 8 =$
$4 \times 10 =$	$3 \times 2 =$	$3 \times 9 =$
$10 \times 2 =$	$4 \times 4 =$	$2 \times 1 =$
$5 \times 1 =$	$6 \times 9 =$	$3 \times 8 =$
$8 \times 3 =$	$2 \times 10 =$	$6 \times 3 =$
$8 \times 2 =$	$7 \times 1 =$	$1 \times 7 =$
$8 \times 8 =$	$7 \times 2 =$	$2 \times 8 =$
$9 \times 1 =$	$10 \times 5 =$	$1 \times 6 =$
$9 \times 4 =$	$4 \times 9 =$	$10 \times 7 =$
$6 \times 10 =$	$7 \times 6 =$	$8 \times 5 =$

MATHS LAB

Objective : To learn and reinforce the concept of multiplication

Materials Required : Bingo cards, Pencils, Crayons for all students

For example,

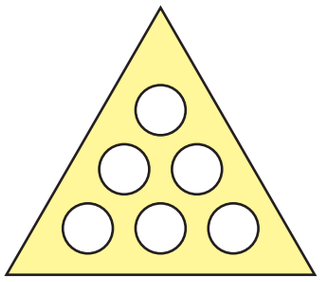

This is a bingo card.

Steps :

1. Give each student a card like the one shown above, with 6 circles in each card.
2. Ask the students to write any 6 multiples of 3 in the circles.
3. Give a crayon to each student. Start calling out the multiples of 3 in any order. If a student has one of the called out numbers in his card, then he should colour that circle.

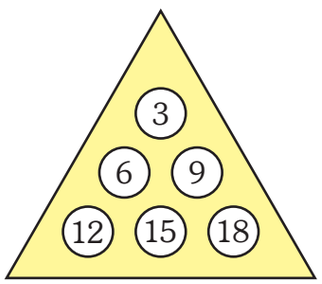

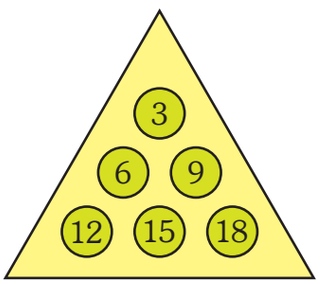

   There are 3 ways of completing first.

   – The three corners

   – Each row

   – All the circles

It is an excellent way of finding out if they know all the multiples of a given number. The game could be played many times to help every child get a chance to complete first.

MULTIPLICATION FACTS

When a number is multiplied by 0, the answer is always zero.

$2 \times 0 = 0$	$14 \times 0 = 0$	$19 \times 0 = 0$

When a number is multiplied by 1, the answer is the number itself.

$7 \times 1 = 7$	$12 \times 1 = 12$	$22 \times 1 = 22$

A change in the order of the factors does not change the answer.

$3 \times 4 = 12$	$4 \times 3 = 12$

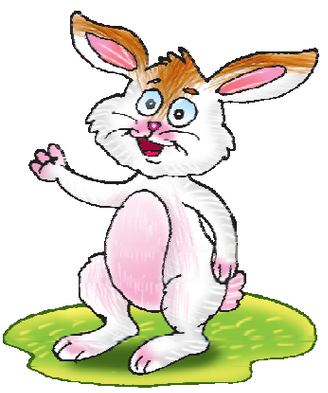

Fill in the blanks.

$3 \times 0 =$ ☐	$10 \times 0 =$ ☐	$5 \times 0 =$ ☐
$12 \times 0 =$ ☐	$4 \times 0 =$ ☐	$8 \times 0 =$ ☐
$14 \times 1 =$ ☐	$23 \times 1 =$ ☐	$7 \times 1 =$ ☐
$27 \times 1 =$ ☐	$18 \times 1 =$ ☐	$21 \times 1 =$ ☐
$3 \times 5 =$ ☐	$5 \times 3 =$ ☐	
$7 \times 4 =$ ☐	$4 \times 7 =$ ☐	
$4 \times 2 =$ ☐	$2 \times 4 =$ ☐	

MULTIPLICATION OF A 2-DIGIT NUMBER WITH A 1-DIGIT NUMBER

Example : Multiply 23 by 2.

Step 1 : Multiply the digit 3 in ones place by 2 and write the answer in ones column.

$(3 \times 2 = 6)$

Step 2 : Multiply the digit 2 in tens place by 2 and write the answer in tens column.

$(2 \times 2 = 4)$

So, $23 \times 2 = 46$

T	O
2	3
×	2
4	6

Find the product.

T	O
2	3
×	3

T	O
1	5
×	1

T	O
1	2
×	3

T	O
5	1
×	1

T	O
1	3
×	3

T	O
2	1
×	4

T	O
3	1
×	3

T	O
3	2
×	3

T	O
3	3
×	2

T	O
2	2
×	3

T	O
1	1
×	7

T	O
4	4
×	2

T	O
3	3
×	3

T	O
3	2
×	2

T	O
4	2
×	2

MULTIPLICATION OF A 2-DIGIT NUMBER WITH A 1-DIGIT NUMBER (WITH CARRYING)

Example : Multiply 27 by 3.

Step 1 : Multiply the digit 7 in ones place by 3.
$7 \times 3 = 21$ (2 tens + 1 one)
Write 1 in the ones column of the answer.
Carry 2 tens to the tens column.

Step 2 : Multiply the digit 2 in tens place by 3.
$2 \times 3 = 6$ tens
Add 2 tens (carried from the ones column)
6 tens + 2 tens = 8 tens
Write 8 in the tens column.
Answer is 81.

T	O
②	
2	7
×	3
8	1

Find the product.

T	O
4	8
×	2

T	O
1	3
×	6

T	O
3	9
×	2

T	O
3	6
×	2

T	O
1	4
×	7

T	O
2	5
×	3

T	O
4	5
×	2

T	O
1	8
×	5

T	O
2	4
×	4

T	O
2	8
×	3

T	O
2	7
×	2

T	O
2	6
×	3

T	O
2	4
×	3

T	O
4	5
×	2

T	O
2	4
×	3

MULTIPLICATION OF A 3-DIGIT NUMBER WITH A 1-DIGIT NUMBER (without carrying)

Example : Multiply 224 by 2.

H	T	O
2	2	4
	×	2
4	4	8

Step 1 : Multiply the digit 4 in ones place by 2.
4 ones × 2 = 8 ones. Write 8 in the ones column.

Step 2 : Multiply the digit 2 in tens place by 2.
2 tens × 2 = 4 tens. Write 4 in the tens column.

Step 3 : Multiply the digit 2 in hundreds place by 2.
2 hundreds × 2 = 4 hundreds. Write 4 in the hundreds column.

Answer is 448.

Find the product.

H	T	O
2	2	1
	×	2

H	T	O
3	2	3
	×	2

H	T	O
2	0	4
	×	2

H	T	O
2	0	1
	×	4

H	T	O
3	1	2
	×	3

H	T	O
3	2	1
	×	2

H	T	O
3	0	0
	×	2

H	T	O
1	2	4
	×	2

H	T	O
2	0	0
	×	4

H	T	O
3	3	3
	×	3

H	T	O
2	2	5
	×	1

H	T	O
2	1	3
	×	3

MULTIPLICATION OF A 3-DIGIT NUMBER WITH A 1-DIGIT NUMBER (with carrying)

Example : Multiply 224 by 3.

Step 1 : Multiply the digit 4 in ones place by 3.
4 ones × 3 = 12 ones. (1 ten + 2 ones)
Write 2 in the ones column.
Carry 1 ten to the tens column.

Step 2 : Multiply the digit 2 in tens place by 3.
2 tens × 3 = 6 tens.
Add 1 ten carried from the ones column.
6 tens + 1 ten = 7 tens.
Write 7 in the tens column.

Step 3 : Multiply the digit 2 in hundreds place by 3.
2 hundreds × 3 = 6 hundreds
Write 6 in the hundreds column.
Answer is 672.

H	T	O
	1	
2	2	4
	×	3
6	7	2

Find the product.

H	T	O
2	6	8
	×	2

H	T	O
3	1	8
	×	2

H	T	O
2	3	7
	×	3

H	T	O
2	4	8
	×	3

H	T	O
3	8	7
	×	2

H	T	O
2	4	5
	×	2

H	T	O
1	6	3
	×	4

H	T	O
1	4	8
	×	4

H	T	O
3	5	8
	×	2

H	T	O
1	3	4
	×	7

H	T	O
2	5	8
	×	3

H	T	O
1	4	5
	×	3

H	T	O
4	2	5
	×	2

H	T	O
2	4	7
	×	3

H	T	O
3	8	5
	×	2

H	T	O
3	6	5
	×	2

H	T	O
1	3	7
	×	4

H	T	O
3	8	4
	×	2

H	T	O
1	5	3
	×	5

H	T	O
1	1	6
	×	6

H	T	O
2	5	0
	×	3

H	T	O
1	2	4
	×	8

H	T	O
3	2	5
	×	2

H	T	O
3	6	7
	×	2

H	T	O
1	8	7
	×	5

H	T	O
4	5	5
	×	2

H	T	O
1	2	3
	×	8

H	T	O
1	8	8
	×	4

WORD PROBLEMS

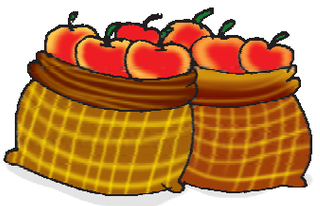

There are 35 bags of apples. Each bag contains 6 apples. How many apples are there in 35 bags ?

H	T	O
	(3)	
	3	5
	×	6
2	1	0

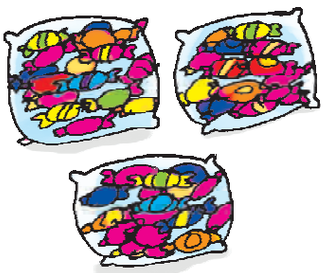

There are 52 toffees in one packet. How many toffees are there in 3 packets ?

H	T	O

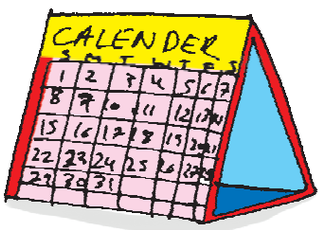

How many days will be there in 32 weeks ? (1 week = 7 days)

H	T	O

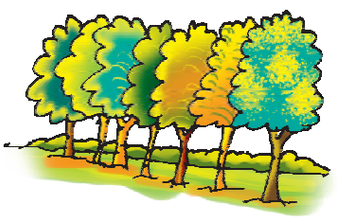

There are 28 rows of trees in a garden. There are 7 trees in each row. How many trees are there in the garden ?

H	T	O

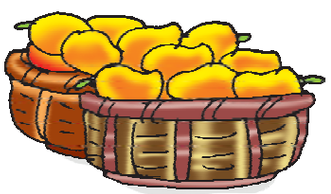

There are 17 mangoes in 1 basket. How many mangoes are there in 4 such baskets ?

H	T	O

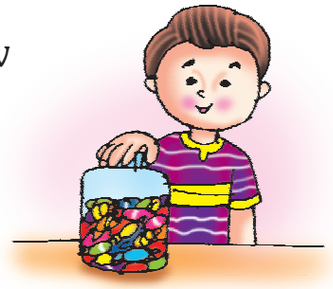

If each boy has 24 toffees, how many toffees do 5 boys have ?

H	T	O

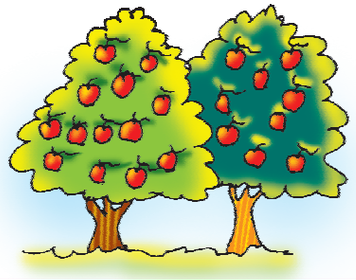

There are 380 apples on a tree. How many apples are there on 2 trees if they have equal number of apples ?

H	T	O

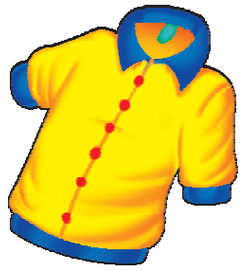

6 buttons are stitched on each shirt. How many buttons are needed for 129 shirts ?

H	T	O

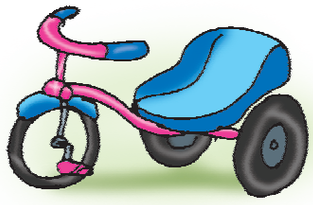

Each tricycle has 3 wheels. How many wheels will be needed for 243 tricycles ?

H	T	O

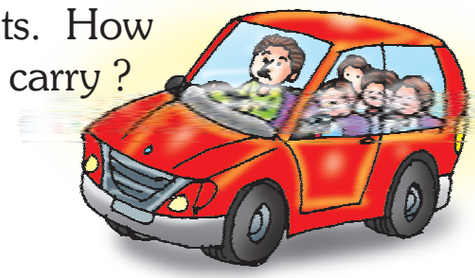

Each car carries 4 students. How many students will 176 cars carry ?

H	T	O

WORKSHEET

1. Recall and fill up the blanks.

6 × 2 = ☐	3 × 5 = ☐	2 × 4 = ☐
4 × 1 = ☐	10 × 9 = ☐	9 × 10 = ☐
5 × 7 = ☐	7 × 3 = ☐	8 × 8 = ☐

2. Multiply.

H	T	O
	3	2
	×	2

H	T	O
	4	3
	×	6

H	T	O
1	2	3
	×	3

H	T	O
3	6	4
	×	2

3. Solve these word problems.

How many days are there in 45 weeks ?

H	T	O

How many wheels are there in 236 auto rickshaws ?

H	T	O

There were 3 children standing in 1 row. How many children will stand in 125 rows ?

H	T	O