HICON SERIES

CLASS 2 LESSON 4

# MATHEMATICS
# MULTIPLICATION

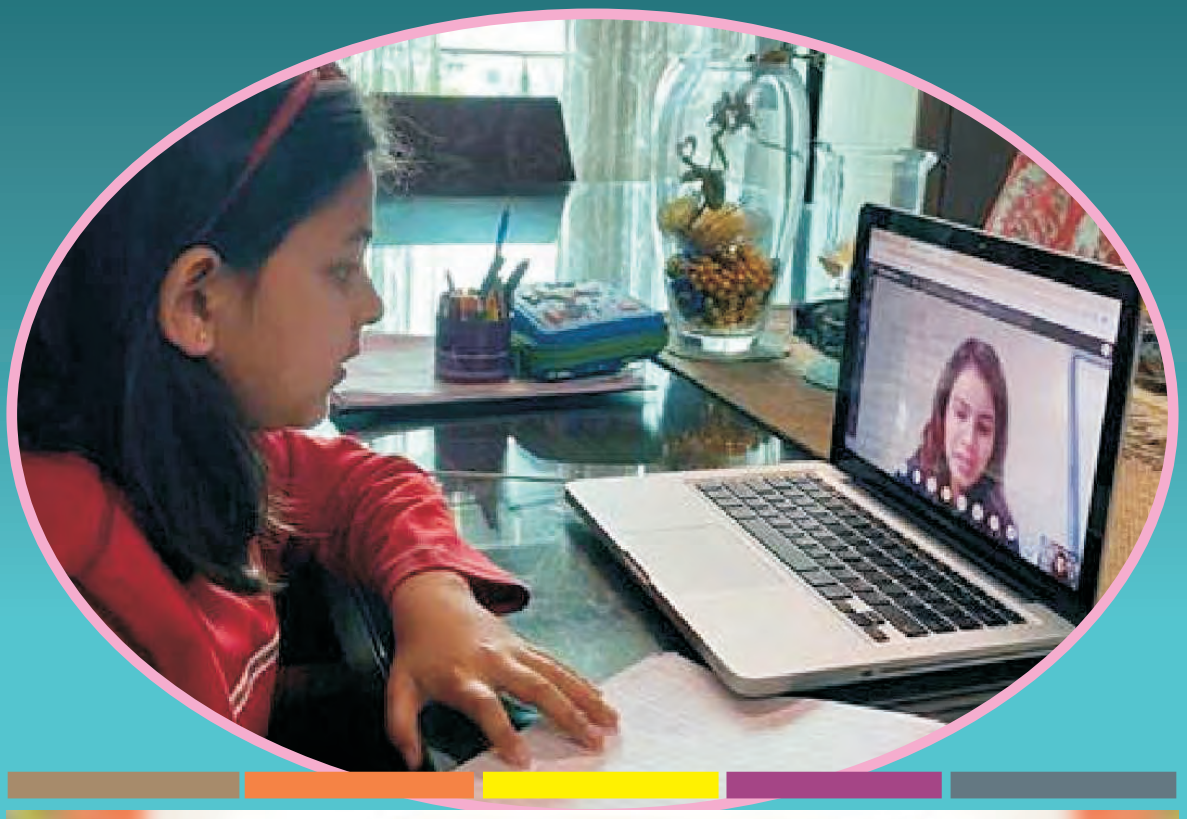

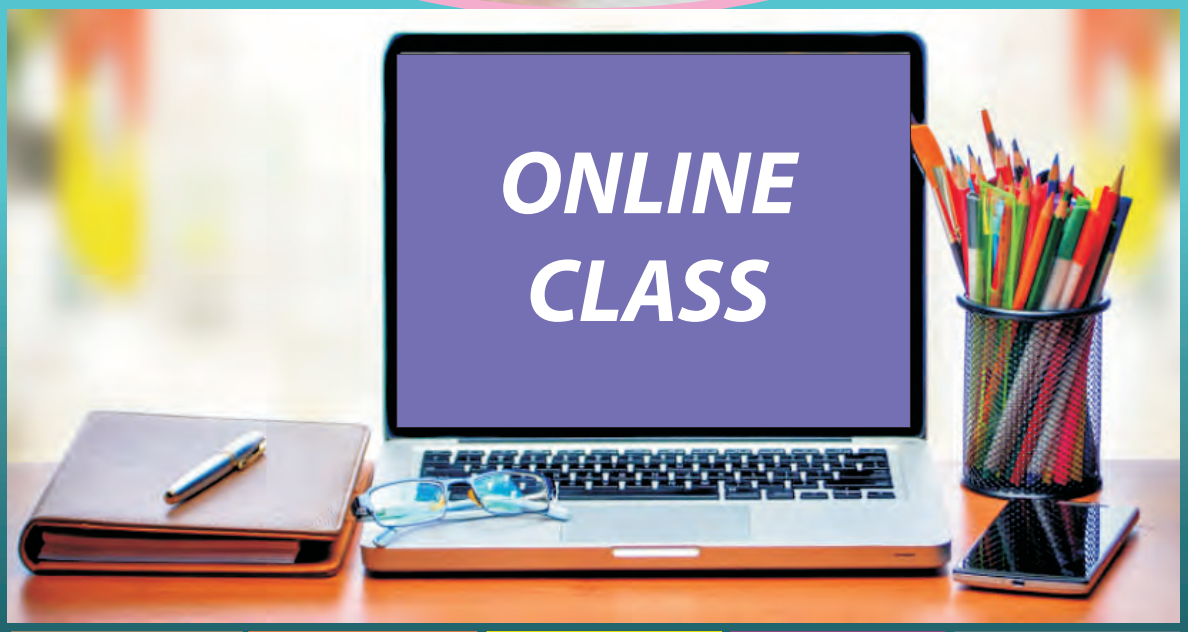


CLICK HERE TO ACTIVATE

LESSON

PART 1

# 4

# MULTIPLICATION

## READY ... STEADY

**Write the following as multiplication statements.**

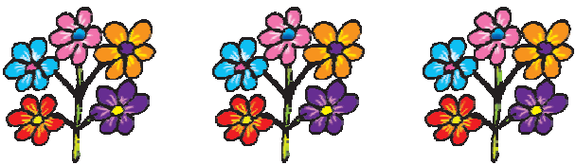

5 + 5 + 5 = ☐ = ◯

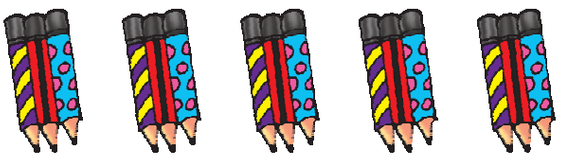

3 + 3 + 3 + 3 + 3 = ☐ = ◯

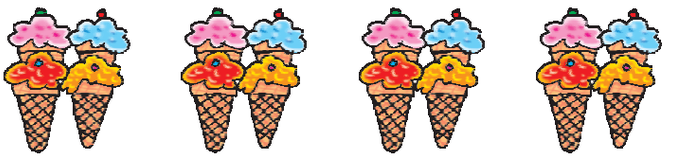

4 + 4 + 4 + 4 = ☐ = ◯

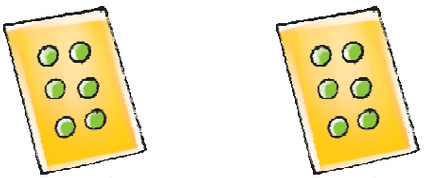

6 + 6 = ☐ = ◯

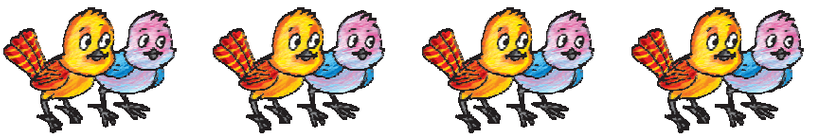

2 + 2 + 2 + 2 = ☐ = ◯

# REPEATED ADDITION IS MULTIPLICATION

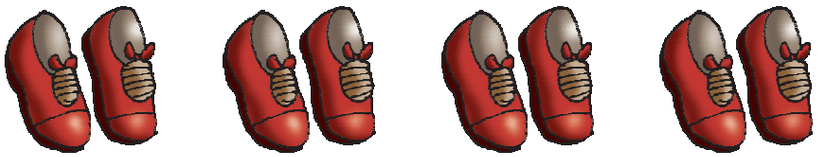

2 + 2 + 2 + 2 = 8

There are 4 groups of 2 shoes each.

How many shoes in all ?

How many times did we add 2 to get 8 ? ____ times.

We say that : 4 times 2 equals 8

or 4 times 2 are 8

We write this as : $4 \times 2 = 8$

Number of groups — Number in each group — Total number

'×' means 'to multiply'. When each group has the same number of objects, we multiply to find the answer.

Repeated addition is multiplication.

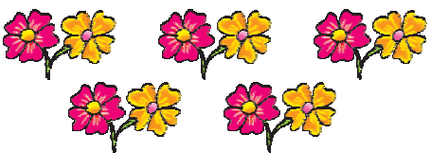

**Count and write.**

Number of groups : _____

Number of flowers in each group : _____

Total number of flowers = _____ × _____ = _____

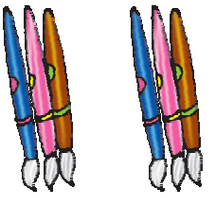

Number of groups : _____

Number of brushes in each group : _____

Total number of brushes = _____ × _____ = _____

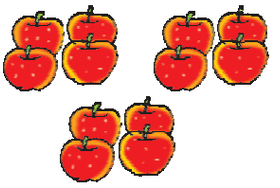

Number of groups : _____

Number of apples in each group : _____

Total number of apples = _____ × _____ = _____

# MULTIPLICATION ON THE NUMBER LINE

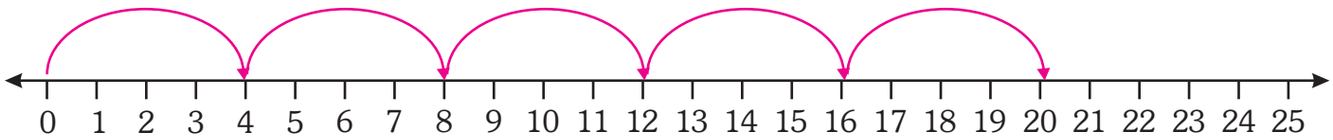

**Example : Multiply 4 by 5.**

$4 \times 5 = \boxed{20}$

**Multiply the following using the number line.**

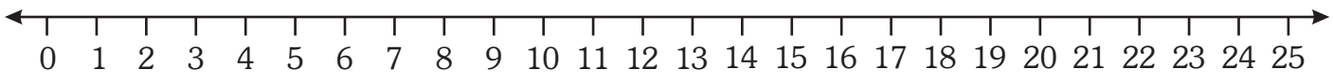


$6 \times 4 = \boxed{\phantom{00}}$

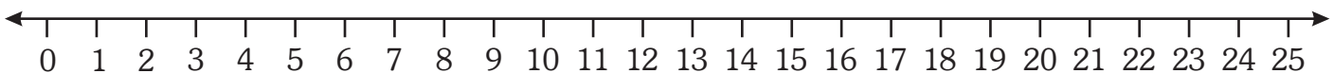


$3 \times 7 = \boxed{\phantom{00}}$

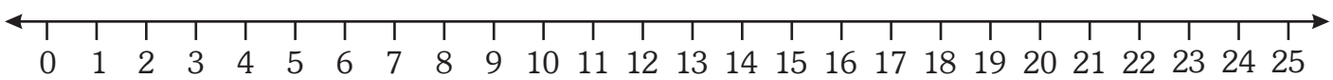


$5 \times 3 = \boxed{\phantom{00}}$

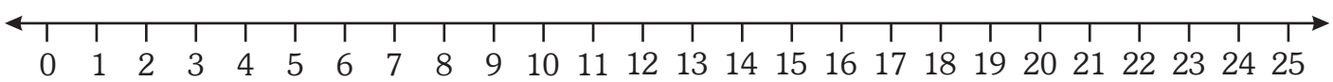


$8 \times 2 = \boxed{\phantom{00}}$

# MULTIPLICATION TABLES

## Table of 5

| | | |
|---|---|---|
| 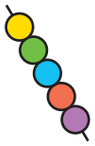 | 1 time 5 is 5 | 1 × 5 = ____ |
| 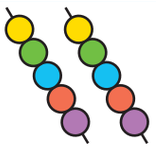 | 2 times 5 is 10 | 2 × 5 = ____ |
| 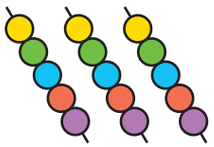 | 3 times 5 is 15 | 3 × 5 = ____ |
| 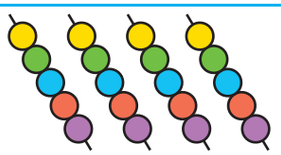 | 4 times 5 is 20 | 4 × 5 = ____ |
| 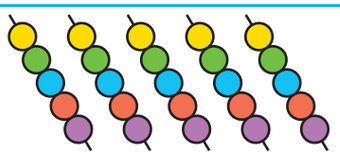 | 5 times 5 is 25 | 5 × 5 = ____ |
| 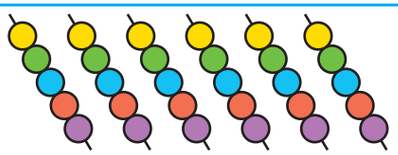 | 6 times 5 is 30 | 6 × 5 = ____ |
| 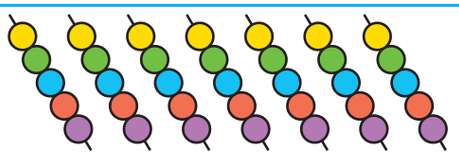 | 7 times 5 is 35 | 7 × 5 = ____ |
| 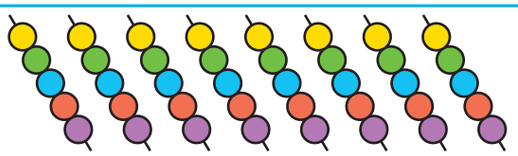 | 8 times 5 is 40 | 8 × 5 = ____ |
| 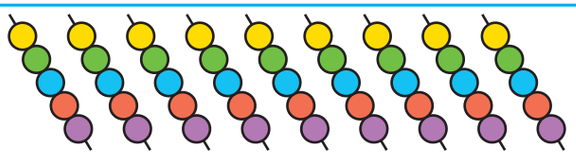 | 9 times 5 is 45 | 9 × 5 = ____ |
| 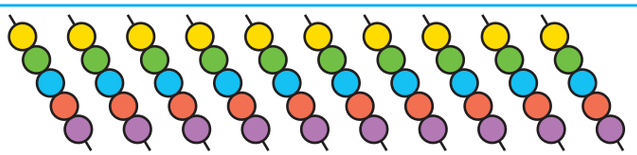 | 10 times 5 is 50 | 10 × 5 = ____ |

## Table of 6

| | | |
|---|---|---|
| 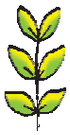 | 1 time 6 is 6 | $1 \times 6 =$ ____ |
| 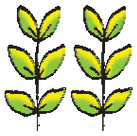 | 2 times 6 is 12 | $2 \times 6 =$ ____ |
| 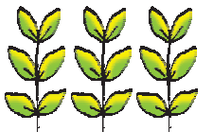 | 3 times 6 is 18 | $3 \times 6 =$ ____ |
| 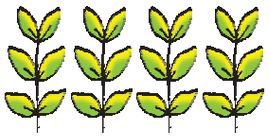 | 4 times 6 is 24 | $4 \times 6 =$ ____ |
| 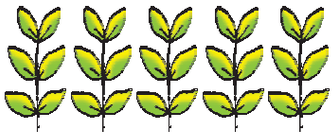 | 5 times 6 is 30 | $5 \times 6 =$ ____ |
| 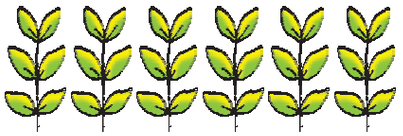 | 6 times 6 is 36 | $6 \times 6 =$ ____ |
| 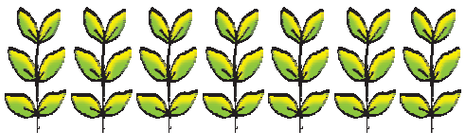 | 7 times 6 is 42 | $7 \times 6 =$ ____ |
| 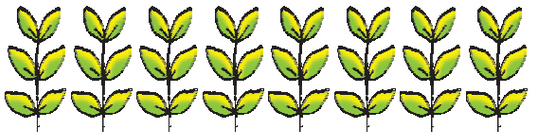 | 8 times 6 is 48 | $8 \times 6 =$ ____ |
| 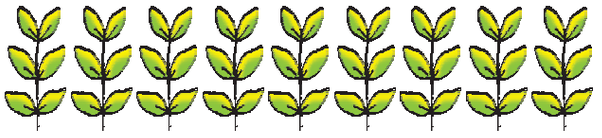 | 9 times 6 is 54 | $9 \times 6 =$ ____ |
| 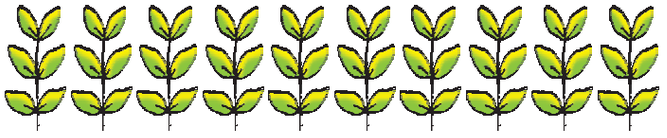 | 10 times 6 is 60 | $10 \times 6 =$ ____ |

## Table of 7

| | | |
|---|---|---|
| 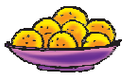 | 1 time 7 is 7 | 1 × 7 = ____ |
| 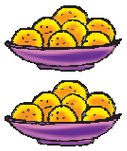 | 2 times 7 is 14 | 2 × 7 = ____ |
| 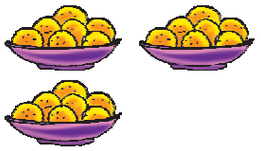 | 3 times 7 is 21 | 3 × 7 = ____ |
| 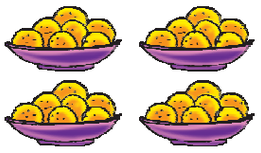 | 4 times 7 is 28 | 4 × 7 = ____ |
| 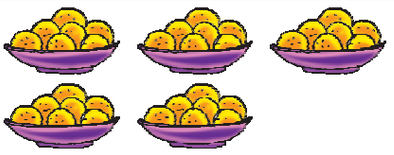 | 5 times 7 is 35 | 5 × 7 = ____ |
| 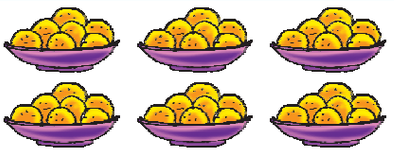 | 6 times 7 is 42 | 6 × 7 = ____ |
| 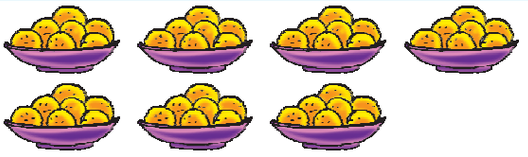 | 7 times 7 is 49 | 7 × 7 = ____ |
| 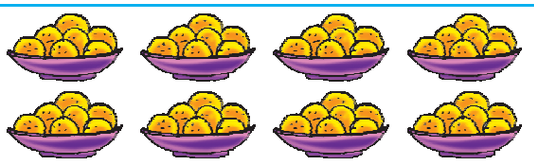 | 8 times 7 is 56 | 8 × 7 = ____ |
| 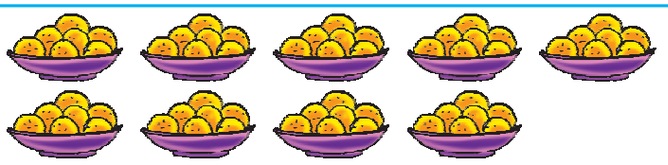 | 9 times 7 is 63 | 9 × 7 = ____ |
| 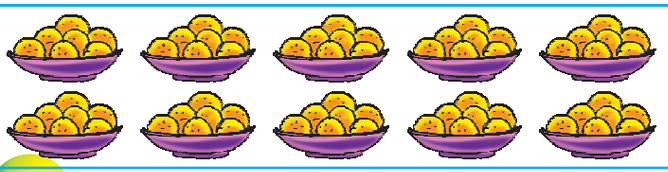 | 10 times 7 is 70 | 10 × 7 = ____ |

## Table of 8

| | | |
|---|---|---|
| 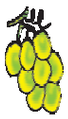 | 1 time 8 is 8 | 1 × 8 = ____ |
| 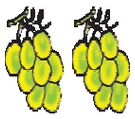 | 2 times 8 is 16 | 2 × 8 = ____ |
| 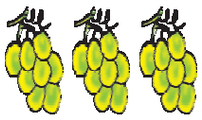 | 3 times 8 is 24 | 3 × 8 = ____ |
| 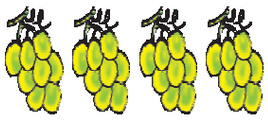 | 4 times 8 is 32 | 4 × 8 = ____ |
| 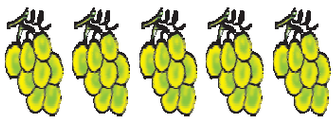 | 5 times 8 is 40 | 5 × 8 = ____ |
| 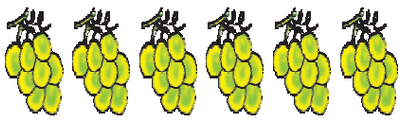 | 6 times 8 is 48 | 6 × 8 = ____ |
| 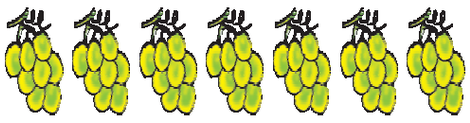 | 7 times 8 is 56 | 7 × 8 = ____ |
| 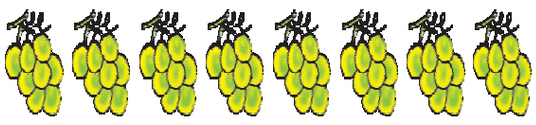 | 8 times 8 is 64 | 8 × 8 = ____ |
| 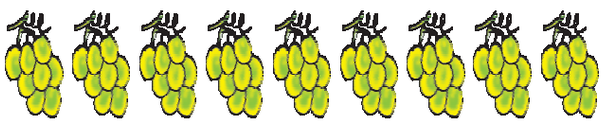 | 9 times 8 is 72 | 9 × 8 = ____ |
| 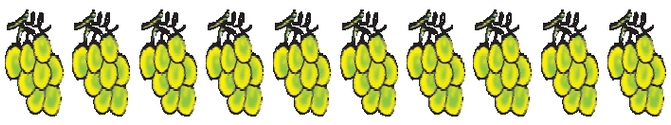 | 10 times 8 is 80 | 10 × 8 = ____ |

## Table of 9

| | | |
|---|---|---|
| 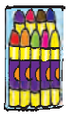 | 1 time 9 is 9 | 1 × 9 = ____ |
| 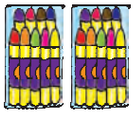 | 2 times 9 is 18 | 2 × 9 = ____ |
| 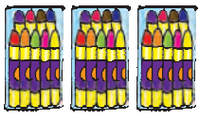 | 3 times 9 is 27 | 3 × 9 = ____ |
| 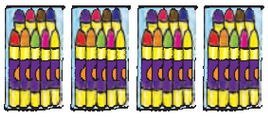 | 4 times 9 is 36 | 4 × 9 = ____ |
| 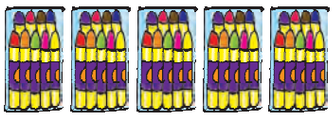 | 5 times 9 is 45 | 5 × 9 = ____ |
| 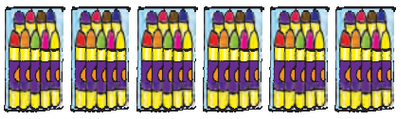 | 6 times 9 is 54 | 6 × 9 = ____ |
| 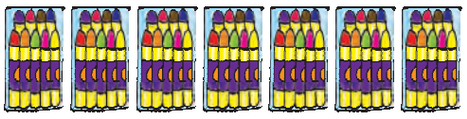 | 7 times 9 is 63 | 7 × 9 = ____ |
| 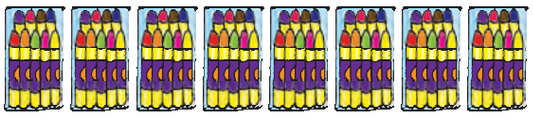 | 8 times 9 is 72 | 8 × 9 = ____ |
| 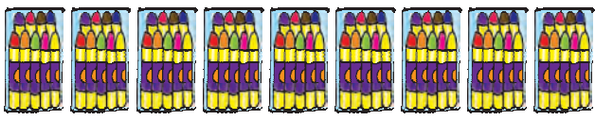 | 9 times 9 is 81 | 9 × 9 = ____ |
| 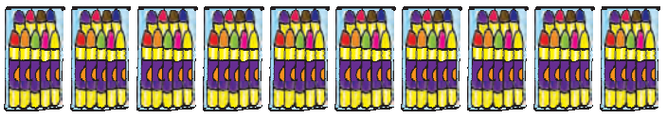 | 10 times 9 is 90 | 10 × 9 = ____ |

## Table of 10

| | | |
|---|---|---|
| 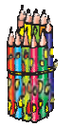 | 1 time 10 is 10 | 1 × 10 = ____ |
| 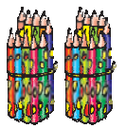 | 2 times 10 is 20 | 2 × 10 = ____ |
| 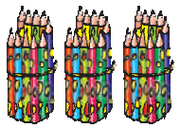 | 3 times 10 is 30 | 3 × 10 = ____ |
| 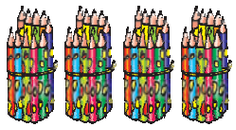 | 4 times 10 is 40 | 4 × 10 = ____ |
| 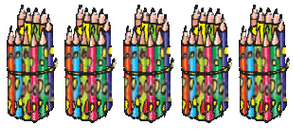 | 5 times 10 is 50 | 5 × 10 = ____ |
| 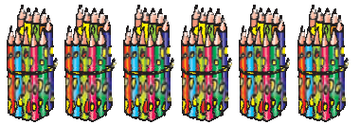 | 6 times 10 is 60 | 6 × 10 = ____ |
| 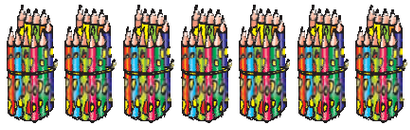 | 7 times 10 is 70 | 7 × 10 = ____ |
| 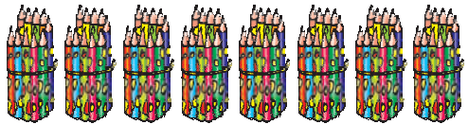 | 8 times 10 is 80 | 8 × 10 = ____ |
| 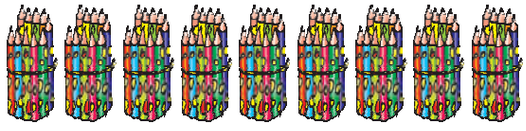 | 9 times 10 is 90 | 9 × 10 = ____ |
| 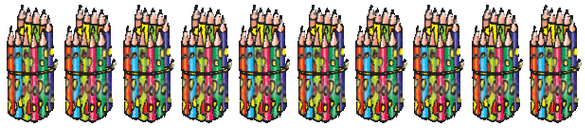 | 10 times 10 is 100 | 10 × 10 = ____ |

## Fill in the blanks

| | | |
|---|---|---|
| $1 \times 8 =$ | $5 \times 5 =$ | $4 \times 7 =$ |
| $6 \times 7 =$ | $2 \times 6 =$ | $5 \times 6 =$ |
| $8 \times 9 =$ | $7 \times 4 =$ | $1 \times 9 =$ |
| $9 \times 3 =$ | $3 \times 5 =$ | $3 \times 8 =$ |
| $4 \times 10 =$ | $3 \times 2 =$ | $3 \times 9 =$ |
| $10 \times 2 =$ | $4 \times 4 =$ | $2 \times 1 =$ |
| $5 \times 1 =$ | $6 \times 9 =$ | $3 \times 8 =$ |
| $8 \times 3 =$ | $2 \times 10 =$ | $6 \times 3 =$ |
| $8 \times 2 =$ | $7 \times 1 =$ | $1 \times 7 =$ |
| $8 \times 8 =$ | $7 \times 2 =$ | $2 \times 8 =$ |
| $9 \times 1 =$ | $10 \times 5 =$ | $1 \times 6 =$ |
| $9 \times 4 =$ | $4 \times 9 =$ | $10 \times 7 =$ |
| $6 \times 10 =$ | $7 \times 6 =$ | $8 \times 5 =$ |

# MATHS LAB

**Objective :** To learn and reinforce the concept of multiplication

**Materials Required :** Bingo cards, Pencils, Crayons for all students

For example,

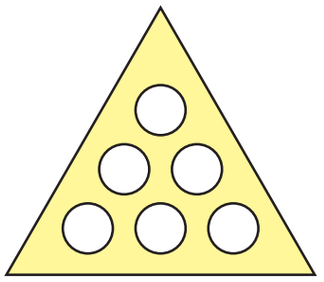

This is a bingo card.

**Steps :**

1. Give each student a card like the one shown above, with 6 circles in each card.
2. Ask the students to write any 6 multiples of 3 in the circles.
3. Give a crayon to each student. Start calling out the multiples of 3 in any order. If a student has one of the called out numbers in his card, then he should colour that circle.

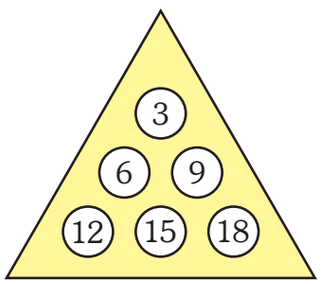

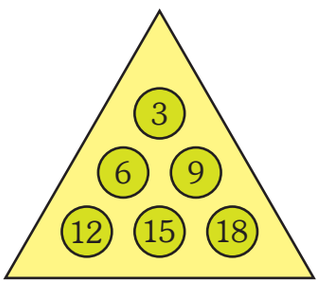

   There are 3 ways of completing first.

   – The three corners

   – Each row

   – All the circles

It is an excellent way of finding out if they know all the multiples of a given number. The game could be played many times to help every child get a chance to complete first.

## MULTIPLICATION FACTS

When a number is multiplied by 0, the answer is always zero.

| | | |
|---|---|---|
| $2 \times 0 = 0$ | $14 \times 0 = 0$ | $19 \times 0 = 0$ |

When a number is multiplied by 1, the answer is the number itself.

| | | |
|---|---|---|
| $7 \times 1 = 7$ | $12 \times 1 = 12$ | $22 \times 1 = 22$ |

A change in the order of the factors does not change the answer.

| | |
|---|---|
| $3 \times 4 = 12$ | $4 \times 3 = 12$ |

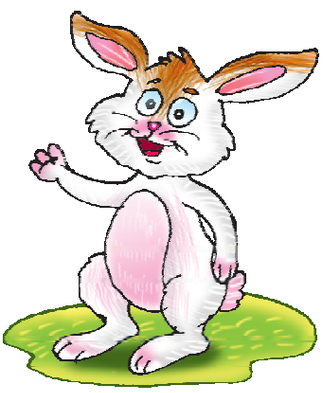

**Fill in the blanks.**

| | | |
|---|---|---|
| $3 \times 0 =$ ☐ | $10 \times 0 =$ ☐ | $5 \times 0 =$ ☐ |
| $12 \times 0 =$ ☐ | $4 \times 0 =$ ☐ | $8 \times 0 =$ ☐ |
| $14 \times 1 =$ ☐ | $23 \times 1 =$ ☐ | $7 \times 1 =$ ☐ |
| $27 \times 1 =$ ☐ | $18 \times 1 =$ ☐ | $21 \times 1 =$ ☐ |
| $3 \times 5 =$ ☐ | $5 \times 3 =$ ☐ | |
| $7 \times 4 =$ ☐ | $4 \times 7 =$ ☐ | |
| $4 \times 2 =$ ☐ | $2 \times 4 =$ ☐ | |

## MULTIPLICATION OF A 2-DIGIT NUMBER WITH A 1-DIGIT NUMBER

**Example :** Multiply 23 by 2.

Step 1 : Multiply the digit 3 in ones place by 2 and write the answer in ones column.

$(3 \times 2 = 6)$

Step 2 : Multiply the digit 2 in tens place by 2 and write the answer in tens column.

$(2 \times 2 = 4)$

So, $23 \times 2 = 46$

| T | O |
|---|---|
| 2 | 3 |
| × | 2 |
| 4 | 6 |

**Find the product.**

| T | O |
|---|---|
| 2 | 3 |
| × | 3 |
| | |

| T | O |
|---|---|
| 1 | 5 |
| × | 1 |
| | |

| T | O |
|---|---|
| 1 | 2 |
| × | 3 |
| | |

| T | O |
|---|---|
| 5 | 1 |
| × | 1 |
| | |

| T | O |
|---|---|
| 1 | 3 |
| × | 3 |
| | |

| T | O |
|---|---|
| 2 | 1 |
| × | 4 |
| | |

| T | O |
|---|---|
| 3 | 1 |
| × | 3 |
| | |

| T | O |
|---|---|
| 3 | 2 |
| × | 3 |
| | |

| T | O |
|---|---|
| 3 | 3 |
| × | 2 |
| | |

| T | O |
|---|---|
| 2 | 2 |
| × | 3 |
| | |

| T | O |
|---|---|
| 1 | 1 |
| × | 7 |
| | |

| T | O |
|---|---|
| 4 | 4 |
| × | 2 |
| | |

| T | O |
|---|---|
| 3 | 3 |
| × | 3 |
| | |

| T | O |
|---|---|
| 3 | 2 |
| × | 2 |
| | |

| T | O |
|---|---|
| 4 | 2 |
| × | 2 |
| | |

# MULTIPLICATION OF A 2-DIGIT NUMBER WITH A 1-DIGIT NUMBER (WITH CARRYING)

**Example :** Multiply 27 by 3.

Step 1 : Multiply the digit 7 in ones place by 3.
$7 \times 3 = 21$ (2 tens + 1 one)
Write 1 in the ones column of the answer.
Carry 2 tens to the tens column.

Step 2 : Multiply the digit 2 in tens place by 3.
$2 \times 3 = 6$ tens
Add 2 tens (carried from the ones column)
6 tens + 2 tens = 8 tens
Write 8 in the tens column.
Answer is 81.

| T | O |
|---|---|
| ② | |
| 2 | 7 |
| × | 3 |
| 8 | 1 |

**Find the product.**

| T | O |
|---|---|
| 4 | 8 |
| × | 2 |
| | |

| T | O |
|---|---|
| 1 | 3 |
| × | 6 |
| | |

| T | O |
|---|---|
| 3 | 9 |
| × | 2 |
| | |

| T | O |
|---|---|
| 3 | 6 |
| × | 2 |
| | |

| T | O |
|---|---|
| 1 | 4 |
| × | 7 |
| | |

| T | O |
|---|---|
| 2 | 5 |
| × | 3 |
| | |

| T | O |
|---|---|
| 4 | 5 |
| × | 2 |
| | |

| T | O |
|---|---|
| 1 | 8 |
| × | 5 |
| | |

| T | O |
|---|---|
| 2 | 4 |
| × | 4 |
| | |

| T | O |
|---|---|
| 2 | 8 |
| × | 3 |
| | |

| T | O |
|---|---|
| 2 | 7 |
| × | 2 |
| | |

| T | O |
|---|---|
| 2 | 6 |
| × | 3 |
| | |

| T | O |
|---|---|
| 2 | 4 |
| × | 3 |
| | |

| T | O |
|---|---|
| 4 | 5 |
| × | 2 |
| | |

| T | O |
|---|---|
| 2 | 4 |
| × | 3 |
| | |

## MULTIPLICATION OF A 3-DIGIT NUMBER WITH A 1-DIGIT NUMBER (without carrying)

**Example :** Multiply 224 by 2.

| H | T | O |
|---|---|---|
| 2 | 2 | 4 |
| | × | 2 |
| 4 | 4 | 8 |

Step 1 : Multiply the digit 4 in ones place by 2.
4 ones × 2 = 8 ones. Write 8 in the ones column.

Step 2 : Multiply the digit 2 in tens place by 2.
2 tens × 2 = 4 tens. Write 4 in the tens column.

Step 3 : Multiply the digit 2 in hundreds place by 2.
2 hundreds × 2 = 4 hundreds. Write 4 in the hundreds column.

Answer is 448.

**Find the product.**

| H | T | O |
|---|---|---|
| 2 | 2 | 1 |
| | × | 2 |
| | | |

| H | T | O |
|---|---|---|
| 3 | 2 | 3 |
| | × | 2 |
| | | |

| H | T | O |
|---|---|---|
| 2 | 0 | 4 |
| | × | 2 |
| | | |

| H | T | O |
|---|---|---|
| 2 | 0 | 1 |
| | × | 4 |
| | | |

| H | T | O |
|---|---|---|
| 3 | 1 | 2 |
| | × | 3 |
| | | |

| H | T | O |
|---|---|---|
| 3 | 2 | 1 |
| | × | 2 |
| | | |

| H | T | O |
|---|---|---|
| 3 | 0 | 0 |
| | × | 2 |
| | | |

| H | T | O |
|---|---|---|
| 1 | 2 | 4 |
| | × | 2 |
| | | |

| H | T | O |
|---|---|---|
| 2 | 0 | 0 |
| | × | 4 |
| | | |

| H | T | O |
|---|---|---|
| 3 | 3 | 3 |
| | × | 3 |
| | | |

| H | T | O |
|---|---|---|
| 2 | 2 | 5 |
| | × | 1 |
| | | |

| H | T | O |
|---|---|---|
| 2 | 1 | 3 |
| | × | 3 |
| | | |

## MULTIPLICATION OF A 3-DIGIT NUMBER WITH A 1-DIGIT NUMBER (with carrying)

**Example :** Multiply 224 by 3.

Step 1 : Multiply the digit 4 in ones place by 3.
4 ones × 3 = 12 ones. (1 ten + 2 ones)
Write 2 in the ones column.
Carry 1 ten to the tens column.

Step 2 : Multiply the digit 2 in tens place by 3.
2 tens × 3 = 6 tens.
Add 1 ten carried from the ones column.
6 tens + 1 ten = 7 tens.
Write 7 in the tens column.

Step 3 : Multiply the digit 2 in hundreds place by 3.
2 hundreds × 3 = 6 hundreds
Write 6 in the hundreds column.
Answer is 672.

| H | T | O |
|---|---|---|
| | 1 | |
| 2 | 2 | 4 |
| | × | 3 |
| 6 | 7 | 2 |

**Find the product.**

| H | T | O |
|---|---|---|
| 2 | 6 | 8 |
| | × | 2 |
| | | |

| H | T | O |
|---|---|---|
| 3 | 1 | 8 |
| | × | 2 |
| | | |

| H | T | O |
|---|---|---|
| 2 | 3 | 7 |
| | × | 3 |
| | | |

| H | T | O |
|---|---|---|
| 2 | 4 | 8 |
| | × | 3 |
| | | |

| H | T | O |
|---|---|---|
| 3 | 8 | 7 |
| | × | 2 |
| | | |

| H | T | O |
|---|---|---|
| 2 | 4 | 5 |
| | × | 2 |
| | | |

| H | T | O |
|---|---|---|
| 1 | 6 | 3 |
| | × | 4 |
| | | |

| H | T | O |
|---|---|---|
| 1 | 4 | 8 |
| | × | 4 |
| | | |

| H | T | O |
|---|---|---|
| 3 | 5 | 8 |
| | × | 2 |
| | | |

| H | T | O |
|---|---|---|
| 1 | 3 | 4 |
| | × | 7 |
| | | |

| H | T | O |
|---|---|---|
| 2 | 5 | 8 |
| | × | 3 |
| | | |

| H | T | O |
|---|---|---|
| 1 | 4 | 5 |
| | × | 3 |
| | | |

| H | T | O |
|---|---|---|
| 4 | 2 | 5 |
| | × | 2 |
| | | |

| H | T | O |
|---|---|---|
| 2 | 4 | 7 |
| | × | 3 |
| | | |

| H | T | O |
|---|---|---|
| 3 | 8 | 5 |
| | × | 2 |
| | | |

| H | T | O |
|---|---|---|
| 3 | 6 | 5 |
| | × | 2 |
| | | |

| H | T | O |
|---|---|---|
| 1 | 3 | 7 |
| | × | 4 |
| | | |

| H | T | O |
|---|---|---|
| 3 | 8 | 4 |
| | × | 2 |
| | | |

| H | T | O |
|---|---|---|
| 1 | 5 | 3 |
| | × | 5 |
| | | |

| H | T | O |
|---|---|---|
| 1 | 1 | 6 |
| | × | 6 |
| | | |

| H | T | O |
|---|---|---|
| 2 | 5 | 0 |
| | × | 3 |
| | | |

| H | T | O |
|---|---|---|
| 1 | 2 | 4 |
| | × | 8 |
| | | |

| H | T | O |
|---|---|---|
| 3 | 2 | 5 |
| | × | 2 |
| | | |

| H | T | O |
|---|---|---|
| 3 | 6 | 7 |
| | × | 2 |
| | | |

| H | T | O |
|---|---|---|
| 1 | 8 | 7 |
| | × | 5 |
| | | |

| H | T | O |
|---|---|---|
| 4 | 5 | 5 |
| | × | 2 |
| | | |

| H | T | O |
|---|---|---|
| 1 | 2 | 3 |
| | × | 8 |
| | | |

| H | T | O |
|---|---|---|
| 1 | 8 | 8 |
| | × | 4 |
| | | |

## WORD PROBLEMS

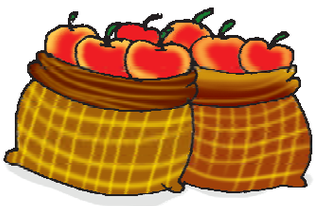

There are 35 bags of apples. Each bag contains 6 apples. How many apples are there in 35 bags ?

| H | T | O |
|---|---|---|
| | (3) | |
| | 3 | 5 |
| | × | 6 |
| 2 | 1 | 0 |

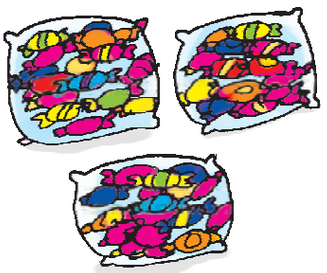

There are 52 toffees in one packet. How many toffees are there in 3 packets ?

| H | T | O |
|---|---|---|
| | | |
| | | |

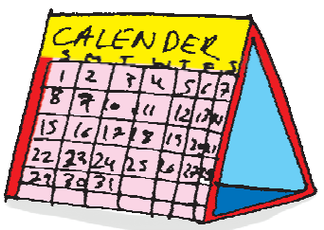

How many days will be there in 32 weeks ? (1 week = 7 days)

| H | T | O |
|---|---|---|
| | | |
| | | |

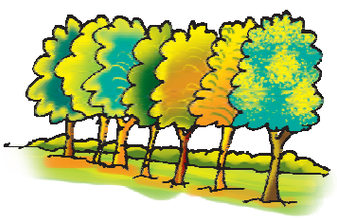

There are 28 rows of trees in a garden. There are 7 trees in each row. How many trees are there in the garden ?

| H | T | O |
|---|---|---|
| | | |
| | | |

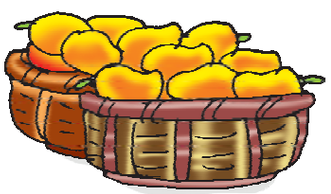

There are 17 mangoes in 1 basket. How many mangoes are there in 4 such baskets ?

| H | T | O |
|---|---|---|
| | | |
| | | |

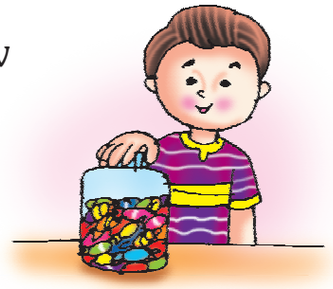

If each boy has 24 toffees, how many toffees do 5 boys have ?

| H | T | O |
|---|---|---|
| | | |
| | | |

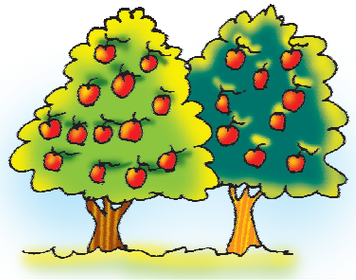

There are 380 apples on a tree. How many apples are there on 2 trees if they have equal number of apples ?

| H | T | O |
|---|---|---|
| | | |
| | | |

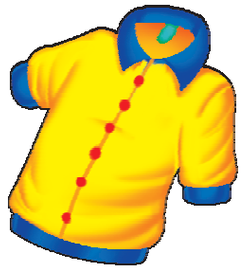

6 buttons are stitched on each shirt. How many buttons are needed for 129 shirts ?

| H | T | O |
|---|---|---|
| | | |
| | | |

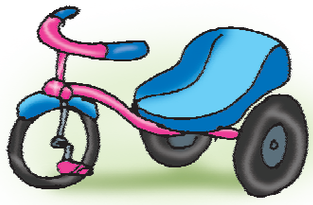

Each tricycle has 3 wheels. How many wheels will be needed for 243 tricycles ?

| H | T | O |
|---|---|---|
| | | |
| | | |

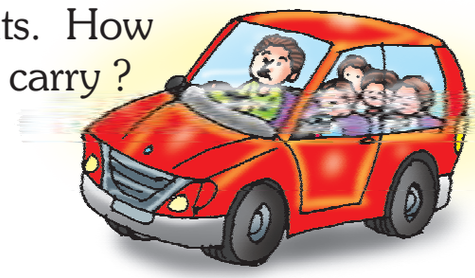

Each car carries 4 students. How many students will 176 cars carry ?

| H | T | O |
|---|---|---|
| | | |
| | | |

# WORKSHEET

## 1. Recall and fill up the blanks.

| | | |
|---|---|---|
| 6 × 2 = ☐ | 3 × 5 = ☐ | 2 × 4 = ☐ |
| 4 × 1 = ☐ | 10 × 9 = ☐ | 9 × 10 = ☐ |
| 5 × 7 = ☐ | 7 × 3 = ☐ | 8 × 8 = ☐ |

## 2. Multiply.

| H | T | O |
|---|---|---|
| | 3 | 2 |
| | × | 2 |
| | | |

| H | T | O |
|---|---|---|
| | 4 | 3 |
| | × | 6 |
| | | |

| H | T | O |
|---|---|---|
| 1 | 2 | 3 |
| | × | 3 |
| | | |

| H | T | O |
|---|---|---|
| 3 | 6 | 4 |
| | × | 2 |
| | | |

## 3. Solve these word problems.

How many days are there in 45 weeks ?

| H | T | O |
|---|---|---|
| | | |
| | | |

How many wheels are there in 236 auto rickshaws ?

| H | T | O |
|---|---|---|
| | | |
| | | |

There were 3 children standing in 1 row. How many children will stand in 125 rows ?

| H | T | O |
|---|---|---|
| | | |
| | | |